Chapter 5

School-Home Letter

Vocabulary

decimal A number with one or more digits to the right of the decimal point

dividend The number that is to be divided in a division problem

divisor The number that divides the dividend

quotient The number that results from dividing

Dear Family,

Throughout the next few weeks, our math class will be learning about decimal division. We will also be learning how to estimate decimal quotients.

You can expect to see homework that involves division of decimals through hundredths.

Here is a sample of how your child is taught to divide decimals.

MODEL Divide Decimals

Divide. $44.8 \div 3.2$

STEP 1

Estimate.

$45 \div 3 = 15$

STEP 2

Make the divisor a whole number by multiplying the divisor and dividend by the same power of 10.

$3.2\overline{)44.8}$

STEP 3

Divide.

$$\begin{array}{r} 14 \\ 32\overline{)448} \\ -32 \\ \hline 128 \\ -128 \\ \hline 0 \end{array}$$

So, $44.8 \div 3.2 = 14$.

Tips

Estimating with Decimals

When estimating, it may be helpful to round the numbers in the problem to compatible numbers. Compatible numbers are pairs of numbers that are easy to compute with mentally.

For example, to estimate $19.68 \div 4.1$, use the compatible numbers 20 and 4: $20 \div 4 = 5$.

Activity

Use trips to grocery or department stores as opportunities to practice decimal division. For example, "Which is the better buy, the 10-ounce box of cereal for \$3.25 or the 15-ounce box for \$4.65?" Work together to write a division sentence to represent each situation. Help your child estimate the quotient and then find the exact answer.

© Houghton Mifflin Harcourt Publishing Company

Capítulo 5

Carta para la casa

Vocabulario

decimal Un número con uno o más dígitos a la derecha del punto decimal

dividendo El número que se va a dividir en un problema de división

divisor El número que divide al dividendo

cociente El número que se obtiene al resolver una división

Querida familia,

Durante las próximas semanas, en la clase de matemáticas aprenderemos la división decimal. También aprenderemos a estimar cocientes decimales.

Llevaré a casa tareas con actividades que incluyan división de decimales hasta las centésimas.

Este es un ejemplo de cómo vamos a dividir decimales.

MODELO Dividir decimales

Divide $44.8 \div 3.2$

PASO 1

Estima. $45 \div 3 = 15$

PASO 2

Convierte el divisor a un número entero multiplicando el divisor y el dividendo por la misma potencia de 10.

$3.2\overline{)44.8}$

PASO 3

Divide.

$$\begin{array}{r} 14 \\ 32\overline{)448} \\ -32 \\ \hline 128 \\ -128 \\ \hline 0 \end{array}$$

Por lo tanto, $44.8 \div 3.2 = 14$.

Pistas

Estimar con decimales

Al estimar, puede resultar útil redondear los números del problema a números compatibles. Los números compatibles son pares de números que son fáciles de computar mentalmente.

Por ejemplo, para estimar $19.68 \div 4.1$, usa los números compatibles 20 y 4: $20 \div 4 = 5$.

Actividad

Use los paseos a las tiendas de alimentos o departamentales para practicar la división decimal. Por ejemplo, "¿Qué conviene comprar, la caja de cereales de 10 onzas por $\$3.25$ o la caja de 15 onzas por $\$4.65$?" Trabajen juntos para escribir el enunciado de división que represente cada situación. Ayude a su hijo o hija a estimar el cociente y luego hallen la respuesta exacta.

© Houghton Mifflin Harcourt Publishing Company

Name _____

Division Patterns with Decimals

Complete the pattern.

1. $78.3 \div 1 =$ 78.3

$78.3 \div 10 =$ 7.83

$78.3 \div 100 =$ 0.783

2. $179 \div 10^0 =$ _____

$179 \div 10^1 =$ _____

$179 \div 10^2 =$ _____

$179 \div 10^3 =$ _____

3. $87.5 \div 10^0 =$ _____

$87.5 \div 10^1 =$ _____

$87.5 \div 10^2 =$ _____

4. $124 \div 1 =$ _____

$124 \div 10 =$ _____

$124 \div 100 =$ _____

$124 \div 1{,}000 =$ _____

5. $18 \div 1 =$ _____

$18 \div 10 =$ _____

$18 \div 100 =$ _____

$18 \div 1{,}000 =$ _____

6. $23 \div 10^0 =$ _____

$23 \div 10^1 =$ _____

$23 \div 10^2 =$ _____

$23 \div 10^3 =$ _____

7. $51.8 \div 1 =$ _____

$51.8 \div 10 =$ _____

$51.8 \div 100 =$ _____

8. $49.3 \div 10^0 =$ _____

$49.3 \div 10^1 =$ _____

$49.3 \div 10^2 =$ _____

9. $32.4 \div 10^0 =$ _____

$32.4 \div 10^1 =$ _____

$32.4 \div 10^2 =$ _____

Problem Solving REAL WORLD

10. The local café uses 510 cups of mixed vegetables to make 1,000 quarts of beef barley soup. Each quart of soup contains the same amount of vegetables. How many cups of vegetables are in each quart of soup?

_____

11. The same café uses 18.5 cups of flour to make 100 servings of pancakes. How many cups of flour are in one serving of pancakes?

_____

© Houghton Mifflin Harcourt Publishing Company

Lesson Check

1. The Statue of Liberty is 305.5 feet tall, from the foundation of its pedestal to the top of its torch. Isla is building a model of the statue. The model will be one-hundredth as tall as the actual statue. How tall will the model be?

   Ⓐ 0.3055 foot

   Ⓑ 3.055 feet

   Ⓒ 30.55 feet

   Ⓓ 30,550 feet

2. Sue's teacher asked her to find $42.6 \div 10^2$. How should Sue move the decimal point to get the correct quotient?

   Ⓐ 2 places to the right

   Ⓑ 1 place to the right

   Ⓒ 1 place to the left

   Ⓓ 2 places to the left

Spiral Review

3. In the number 956,783,529, how does the value of the digit 5 in the ten millions place compare to the digit 5 in the hundreds place? **(Lesson 1.2)**

   Ⓐ 100 times as much as

   Ⓑ 1,000 times as much as

   Ⓒ 10,000 times as much as

   Ⓓ 100,000 times as much as

4. Taylor has $97.23 in her checking account. She uses her debit card to spend $29.74 and then deposits $118.08 into her account. What is Taylor's new balance? **(Lesson 3.11)**

   Ⓐ $8.89

   Ⓑ $185.57

   Ⓒ $215.31

   Ⓓ $245.05

5. At the bank, Brent exchanges $50 in bills for 50 one-dollar coins. The total mass of the coins is 405 grams. Estimate the mass of 1 one-dollar coin. **(Lesson 2.5)**

   Ⓐ 1 gram

   Ⓑ 8 grams

   Ⓒ 50 grams

   Ⓓ 100 grams

6. A commercial jetliner has 245 passenger seats. The seats are arranged in 49 equal rows. How many seats are in each row? **(Lesson 2.6)**

   Ⓐ 5

   Ⓑ 49

   Ⓒ 245

   Ⓓ 1,225

© Houghton Mifflin Harcourt Publishing Company

Name _____

Divide Decimals by Whole Numbers

Use the model to complete the number sentence.

1.

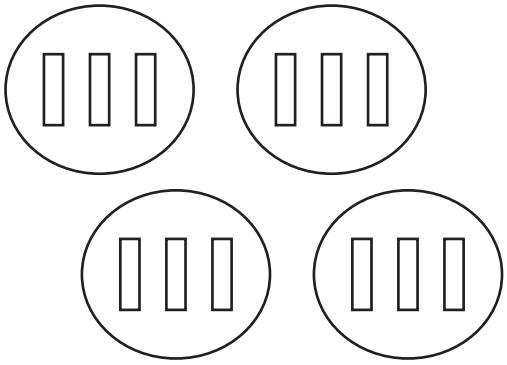

$1.2 \div 4 =$ 0.3

2.

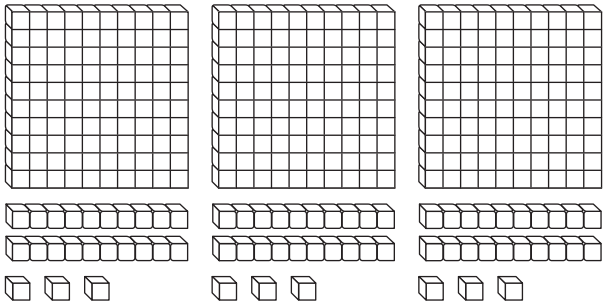

$3.69 \div 3 =$ _____

Divide. Use base-ten blocks.

3. $4.9 \div 7 =$ _____

4. $3.6 \div 9 =$ _____

5. $2.4 \div 8 =$ _____

6. $6.48 \div 4 =$ _____

7. $3.01 \div 7 =$ _____

8. $4.26 \div 3 =$ _____

Problem Solving REAL WORLD

9. In PE class, Carl runs a distance of 1.17 miles in 9 minutes. At that rate, how far does Carl run in one minute?

_____

10. Marianne spends \$9.45 on 5 greeting cards. Each card costs the same amount. What is the cost of one greeting card?

_____

© Houghton Mifflin Harcourt Publishing Company

Lesson Check

1.

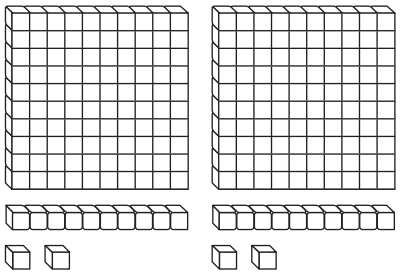

Which division sentence does the model below represent?

Ⓐ $1.12 \div 2 = 0.56$

Ⓑ $2.24 \div 2 = 1.12$

Ⓒ $2.24 \div 4 = 0.56$

Ⓓ $3.36 \div 3 = 1.12$

2. A bunch of 4 bananas contains a total of 5.92 grams of protein. Suppose each banana contains the same amount of protein. How much protein is in one banana?

Ⓐ 1.48 grams

Ⓑ 2.96 grams

Ⓒ 9.92 grams

Ⓓ 23.68 grams

Spiral Review

3. At the deli, one pound of turkey costs $7.98. Mr. Epstein buys 3 pounds of turkey. How much will the turkey cost? **(Lesson 4.5)**

Ⓐ $2.66

Ⓑ $7.98

Ⓒ $15.96

Ⓓ $23.94

4. Mrs. Cho drives 45 miles in 1 hour. If her speed stays constant, how many hours will it take for her to drive 405 miles? **(Lesson 2.6)**

Ⓐ 360 hours

Ⓑ 45 hours

Ⓒ 9 hours

Ⓓ 8 hours

5. Which list shows the following numbers in order from least to greatest? **(Lesson 3.3)**

1.23; 1.2; 2.31; 3.2

Ⓐ 1.23, 1.2, 2.31, 3.2

Ⓑ 1.2, 1.23, 2.31, 3.2

Ⓒ 3.2, 2.31, 1.23, 1.2

Ⓓ 1.2, 1.23, 3.2, 2.31

6. Over the weekend, Aiden spent 15 minutes on his math homework. He spent three times as much time on his science homework. How much time did Aiden spend on his science homework? **(Lesson 1.6)**

Ⓐ 5 minutes

Ⓑ 15 minutes

Ⓒ 30 minutes

Ⓓ 45 minutes

© Houghton Mifflin Harcourt Publishing Company

Name _____

Estimate Quotients

Use compatible numbers to estimate the quotient.

1. 19.7 ÷ 3

18 ÷ 3 = 6

2. 394.6 ÷ 9

3. 308.3 ÷ 15

Estimate the quotient.

4. 63.5 ÷ 5

5. 57.8 ÷ 81

6. 172.6 ÷ 39

7. 43.6 ÷ 8

8. 2.8 ÷ 6

9. 467.6 ÷ 8

10. 209.3 ÷ 48

11. 737.5 ÷ 9

12. 256.1 ÷ 82

Problem Solving REAL WORLD

13. Taylor uses 645.6 gallons of water in 7 days. Suppose he uses the same amount of water each day. About how much water does Taylor use each day?

_____

14. On a road trip, Sandy drives 368.7 miles. Her car uses a total of 18 gallons of gas. About how many miles per gallon does Sandy's car get?

_____

© Houghton Mifflin Harcourt Publishing Company

Lesson Check

1. Terry bicycled 64.8 miles in 7 hours. Which is the best estimate of the average number of miles she bicycled each hour?

   (A) about 0.8 mile
   (B) about 0.9 mile
   (C) about 8 miles
   (D) about 9 miles

2. Which is the best estimate for the following quotient?

   $$891.3 \div 28$$

   (A) about 3
   (B) about 4
   (C) about 30
   (D) about 40

Spiral Review

3. An object that weighs 1 pound on Earth weighs 1.19 pounds on Neptune. Suppose a dog weighs 9 pounds on Earth. How much would the same dog weigh on Neptune? **(Lesson 4.3)**

   (A) 0.1071 pound
   (B) 1.071 pounds
   (C) 10.71 pounds
   (D) 107.1 pounds

4. A bookstore orders 200 books. The books are packaged in boxes that hold 24 books each. All the boxes the bookstore receives are full, except one. How many boxes does the bookstore receive? **(Lesson 2.7)**

   (A) 8
   (B) 9
   (C) 10
   (D) 11

5. Tara has $2,000 in her savings account. David has one-tenth as much as Tara in his savings account. How much does David have in his savings account? **(Lesson 4.1)**

   (A) $2
   (B) $20
   (C) $200
   (D) $20,000

6. Which of the following statements is true? **(Lesson 3.3)**

   (A) $7.63 > 7.629$
   (B) $5.134 > 5.14$
   (C) $8.23 < 8.230$
   (D) $4.079 = 4.790$

© Houghton Mifflin Harcourt Publishing Company

Name _____

Division of Decimals by Whole Numbers

Divide.

1. $7\overline{)9.24}$ = 1.32

$$\begin{array}{r} 1.32 \\ 7\overline{)9.24} \\ -7 \\ \hline 22 \\ -21 \\ \hline 14 \\ -14 \\ \hline 0 \end{array}$$

2. $6\overline{)5.04}$

3. $23\overline{)85.1}$

4. $36\overline{)86.4}$

5. $6\overline{)\$6.48}$

6. $8\overline{)59.2}$

7. $5\overline{)2.35}$

8. $41\overline{)278.8}$

9. $19\overline{)\$70.49}$

10. $4\overline{)\$9.48}$

11. $18\overline{)82.8}$

12. $37\overline{)32.93}$

Problem Solving REAL WORLD

13. On Saturday, 12 friends go ice skating. Altogether, they pay \$83.40 for admission. They share the cost equally. How much does each person pay?

_____

14. A team of 4 people participates in a 400-yard relay race. Each team member runs the same distance. The team completes the race in a total of 53.2 seconds. What is the average running time for each person?

_____

© Houghton Mifflin Harcourt Publishing Company

Lesson Check

1. Theresa pays $9.56 for 4 pounds of tomatoes. What is the cost of 1 pound of tomatoes?

   (A) $0.24
   (B) $2.39
   (C) $23.90
   (D) $38.24

2. Robert wrote the division problem below. What is the quotient?

   $$13\overline{)83.2}$$

   (A) 6.4
   (B) 6.6
   (C) 64
   (D) 66

Spiral Review

3. What is the value of the following expression? **(Lesson 1.12)**

   $$2 \times \{6 + [12 \div (3 + 1)]\} - 1$$

   (A) 13
   (B) 17
   (C) 18
   (D) 21

4. Last month, Dory biked 11 times as many miles as Karly. Together they biked a total of 156 miles. How many miles did Dory bike last month? **(Lesson 2.9)**

   (A) 11 miles
   (B) 13 miles
   (C) 142 miles
   (D) 143 miles

5. Jin ran 15.2 miles over the weekend. He ran 6.75 miles on Saturday. How many miles did he run on Sunday? **(Lesson 3.9)**

   (A) 8.45 miles
   (B) 8.55 miles
   (C) 9.45 miles
   (D) 9.55 miles

6. A bakery used 475 pounds of apples to make 1,000 apple tarts. Each tart contains the same amount of apples. How many pounds of apples are used in each tart? **(Lesson 5.1)**

   (A) 47.5 pounds
   (B) 4.75 pounds
   (C) 0.475 pound
   (D) 0.0475 pound

© Houghton Mifflin Harcourt Publishing Company

Name _____

Decimal Division

Use the model to complete the number sentence.

1.

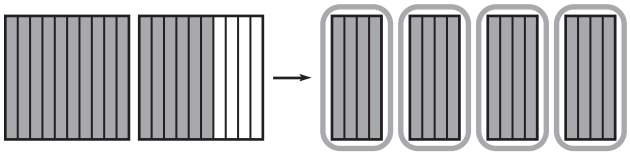

$1.6 \div 0.4 =$ 4

2.

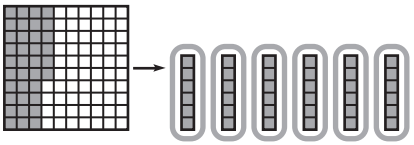

$0.36 \div 0.06 =$ _____

Divide. Use decimal models.

3. $2.8 \div 0.7 =$ _____

4. $0.40 \div 0.05 =$ _____

5. $0.45 \div 0.05 =$ _____

6. $1.62 \div 0.27 =$ _____

7. $0.56 \div 0.08 =$ _____

8. $1.8 \div 0.9 =$ _____

Problem Solving REAL WORLD

9. Keisha buys 2.4 kilograms of rice. She separates the rice into packages that contain 0.4 kilogram of rice each. How many packages of rice can Keisha make?

_____

10. Leighton is making cloth headbands. She has 4.2 yards of cloth. She uses 0.2 yard of cloth for each headband. How many headbands can Leighton make from the length of cloth she has?

_____

© Houghton Mifflin Harcourt Publishing Company

Lesson Check

1.

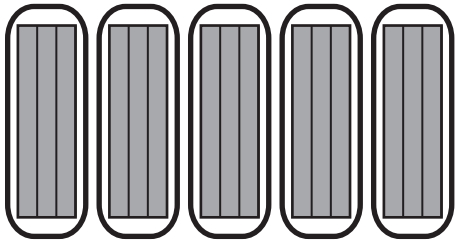

What number sentence does the model represent?

Ⓐ $1.5 \div 0.3 = 5$

Ⓑ $1.5 \div 0.5 = 3$

Ⓒ $0.9 \div 0.3 = 3$

Ⓓ $2.5 \div 0.5 = 5$

2. Morris has 1.25 pounds of strawberries. He uses 0.25 pound of strawberries to make one serving. How many servings can Morris make?

Ⓐ 0.25

Ⓑ 0.5

Ⓒ 1.25

Ⓓ 5

Spiral Review

3. Which property does the following equation show? **(Lesson 1.3)**

$$5 + 7 + 9 = 7 + 5 + 9$$

Ⓐ Commutative Property of Addition

Ⓑ Associative Property of Addition

Ⓒ Commutative Property of Multiplication

Ⓓ Associative Property of Multiplication

4. An auditorium has 25 rows with 45 seats in each row. How many seats are there in all? **(Lesson 1.7)**

Ⓐ 25

Ⓑ 45

Ⓒ 125

Ⓓ $1{,}125$

5. Volunteers at an animal shelter divided 132 pounds of dry dog food equally into 16 bags. How many pounds of dog food did they put in each bag? **(Lesson 2.7)**

Ⓐ 8 pounds

Ⓑ $8\frac{1}{4}$ pounds

Ⓒ $8\frac{1}{2}$ pounds

Ⓓ 9 pounds

6. At the movies, Aaron buys popcorn for $\$5.25$ and a bottle of water for $\$2.50$. He pays with a $\$10$ bill. How much change should Aaron receive? **(Lesson 3.11)**

Ⓐ $\$2.25$

Ⓑ $\$2.50$

Ⓒ $\$5.25$

Ⓓ $\$7.75$

© Houghton Mifflin Harcourt Publishing Company

Name _____

Divide Decimals

Divide.

1. $0.4\overline{)8.4}$

Multiply both 0.4 and 8.4 by 10 to make the divisor a whole number. Then divide.

$$\begin{array}{r} 21 \\ 4\overline{)84} \\ -8 \\ \hline 04 \\ -4 \\ \hline 0 \end{array}$$

2. $0.2\overline{)0.4}$

3. $0.07\overline{)1.68}$

4. $0.37\overline{)5.18}$

5. $0.4\overline{)10.4}$

6. $6.3 \div 0.7$

7. $1.52 \div 1.9$

8. $12.24 \div 0.34$

9. $10.81 \div 2.3$

Problem Solving REAL WORLD

10. At the market, grapes cost \$0.85 per pound. Clarissa buys grapes and pays a total of \$2.55. How many pounds of grapes does she buy?

_____

11. Damon kayaks on a river near his home. He plans to kayak a total of 6.4 miles. Damon kayaks at an average speed of 1.6 miles per hour. How many hours will it take Damon to kayak the 6.4 miles?

_____

© Houghton Mifflin Harcourt Publishing Company

Lesson Check

1. Lee walked a total of 4.48 miles. If he walks 1.4 miles each hour. How long did Lee walk?

   (A) 3.08 hours

   (B) 3.2 hours

   (C) 6.272 hours

   (D) 32 hours

2. Janelle has 3.6 yards of wire, which she wants to use to make bracelets. She needs 0.3 yard for each bracelet. Altogether, how many bracelets can Janelle make?

   (A) 1.08

   (B) 3.3

   (C) 3.9

   (D) 12

Spiral Review

3. Susie's teacher asks her to complete the multiplication problem below. What is the product? **(Lesson 4.7)**

$$\begin{array}{r} 0.3 \\ \times \quad 3.7 \\ \hline \end{array}$$

   (A) 0.111

   (B) 1.11

   (C) 11.1

   (D) 111

4. At an Internet store, a laptop computer costs \$724.99. At a local store, the same computer costs \$879.95. What is the difference in prices? **(Lesson 3.9)**

   (A) \$154.96

   (B) \$155.04

   (C) \$155.16

   (D) \$155.96

5. Continue the pattern below. What is the quotient $75.8 \div 10^2$? **(Lesson 5.1)**

$$75.8 \div 10^0 = 75.8$$

$$75.8 \div 10^1 = \_\_\_\_\_$$

$$75.8 \div 10^2 = \_\_\_\_\_$$

   (A) 0.758

   (B) 7.58

   (C) 758

   (D) 7,580

6. Which number will make the following statement true? **(Lesson 3.3)**

$$58.827 < 58.\square 1$$

   (A) 2

   (B) 3

   (C) 8

   (D) 9

© Houghton Mifflin Harcourt Publishing Company

Name _____

Write Zeros in the Dividend

Divide.

1. $6\overline{)23.70}$ = 3.95

$$\begin{array}{r} 3.95 \\ 6\overline{)23.70} \\ -18 \\ \hline 57 \\ -54 \\ \hline 30 \\ -30 \\ \hline 0 \end{array}$$

2. $25\overline{)405}$

3. $0.6\overline{)12.9}$

4. $0.8\overline{)30}$

5. $4\overline{)36.2}$

6. $35\overline{)97.3}$

7. $7.8 \div 15$

8. $49 \div 14$

9. $52.2 \div 12$

10. $1.14 \div 0.76$

11. $20.2 \div 4$

12. $138.4 \div 16$

Problem Solving REAL WORLD

13. Mark has a board that is 12 feet long. He cuts the board into 8 pieces that are the same length. How long is each piece?

_____

14. Josh pays \$7.59 for 2.2 pounds of ground turkey. What is the price per pound of the ground turkey?

_____

© Houghton Mifflin Harcourt Publishing Company

Lesson Check

1. Tina divides 21.4 ounces of trail mix equally into 5 bags. How many ounces of trail mix are in each bag?

   Ⓐ 0.428 ounce

   Ⓑ 4.28 ounces

   Ⓒ 42.8 ounces

   Ⓓ 428 ounces

2. A slug crawls 5.62 meters in 0.4 hours. What is the slug's speed in meters per hour?

   Ⓐ 0.1405 meters per hour

   Ⓑ 1.405 meters per hour

   Ⓒ 14.05 meters per hour

   Ⓓ 140.5 meters per hour

Spiral Review

3. Suzy buys 35 pounds of rice. She divides it equally into 100 bags. How many pounds of rice does Suzy put in each bag? **(Lesson 5.1)**

   Ⓐ 0.035 pound

   Ⓑ 0.35 pound

   Ⓒ 3.5 pounds

   Ⓓ 3,500 pounds

4. Juliette spends $6.12 at the store. Morgan spends 3 times as much as Juliette. Jonah spends $4.29 more than Morgan. How much money does Jonah spend? **(Lesson 4.5)**

   Ⓐ $31.23

   Ⓑ $22.65

   Ⓒ $10.41

   Ⓓ $5.49

5. A concert sold out for 12 performances. Altogether, 8,208 tickets were sold. How many tickets were sold for each performance? **(Lesson 2.6)**

   Ⓐ 679

   Ⓑ 684

   Ⓒ 689

   Ⓓ 694

6. Jared has two dogs, Spot and Rover. Spot weighs 75.25 pounds. Rover weighs 48.8 pounds more than Spot. How much does Rover weigh? **(Lesson 3.8)**

   Ⓐ 34.45 pounds

   Ⓑ 123.33 pounds

   Ⓒ 124.05 pounds

   Ⓓ 124.5 pounds

© Houghton Mifflin Harcourt Publishing Company

Name _____

Problem Solving • Decimal Operations

1. Lily spent \$30.00 on a T-shirt, a sandwich, and 2 books. The T-shirt cost \$8.95, and the sandwich cost \$7.25. The books each cost the same amount. How much did each book cost?

(2 × cost of each book) + \$8.95 + \$7.25 = \$30.00

\$30.00 − \$8.95 − \$7.25 = (2 × cost of each book)

(2 × cost of each book) = \$13.80
\$13.80 ÷ 2 = \$6.90

\$6.90

2. Meryl spends a total of \$68.82 for 2 pairs of sneakers with the same cost. The sales tax is \$5.32. Meryl also uses a coupon for \$3.00 off her purchase. How much does each pair of sneakers cost?

_____

3. A 6-pack of undershirts costs \$13.98. This is \$3.96 less than the cost of buying 6 individual shirts. If each undershirt costs the same amount, how much does each undershirt cost when purchased individually?

_____

4. Mason spent \$15.85 for 3 notebooks and 2 boxes of markers. The boxes of markers cost \$3.95 each, and the sales tax was \$1.23. Mason also used a coupon for \$0.75 off his purchase. If each notebook had the same cost, how much did each notebook cost?

_____

© Houghton Mifflin Harcourt Publishing Company

Lesson Check

1. Joe spends $8 on lunch and $6.50 on dry cleaning. He also buys 2 shirts that each cost the same amount. Joe spends a total of $52. What is the cost of each shirt?

   (A) $18.25

   (B) $18.75

   (C) $33.75

   (D) $37.50

2. Tina uses a $50 gift certificate to buy a pair of pajamas for $17.97, a necklace for $25.49, and 3 pairs of socks that each cost the same amount. Tina has to pay $0.33 because the gift certificate does not cover the total cost of all the items. How much does each pair of socks cost?

   (A) $0.11

   (B) $2.07

   (C) $2.18

   (D) $2.29

Spiral Review

3. Which list orders the numbers from least to greatest? **(Lesson 3.3)**

   (A) 0.123, 2.13, 3.12, 2.31

   (B) 0.123, 2.13, 2.31, 3.12

   (C) 2.13, 0.123, 3.12, 2.31

   (D) 3.12, 2.31, 2.13, 0.123

4. Stephen wrote the problem $46.8 \div 0.5$. What is the correct quotient? **(Lesson 5.7)**

   (A) 0.936

   (B) 9.36

   (C) 93.6

   (D) 936

5. Sarah, Juan, and Larry are on the track team. Last week, Sarah ran 8.25 miles, Juan ran 11.8 miles, and Larry ran 9.3 miles. How many miles did they run altogether? **(Lesson 3.8)**

   (A) 28.35 miles

   (B) 28.36 miles

   (C) 29.35 miles

   (D) 29.36 miles

6. On a fishing trip, Lucy and Ed caught one fish each. Ed's fish weighed 6.45 pounds. Lucy's fish weighed 1.6 times as much. How much did Lucy's fish weigh? **(Lesson 4.7)**

   (A) 4.85 pounds

   (B) 8.05 pounds

   (C) 10.32 pounds

   (D) 103.20 pounds

© Houghton Mifflin Harcourt Publishing Company

Name _____

Chapter 5 Extra Practice

Lesson 5.1

Complete the pattern.

1. $274 \div 1 =$ _____

$274 \div 10 =$ _____

$274 \div 100 =$ _____

$274 \div 1{,}000 =$ _____

2. $83 \div 1 =$ _____

$83 \div 10 =$ _____

$83 \div 100 =$ _____

$83 \div 1{,}000 =$ _____

3. $12 \div 10^0 =$ _____

$12 \div 10^1 =$ _____

$12 \div 10^2 =$ _____

$12 \div 10^3 =$ _____

Lessons 5.2, 5.4

Use the model to complete the number sentence.

1.

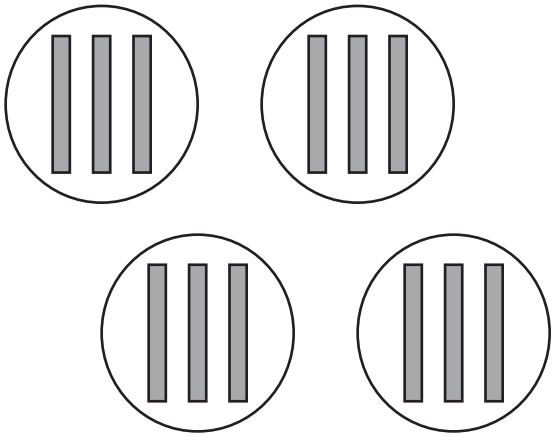

$1.2 \div 4 =$ _____

2.

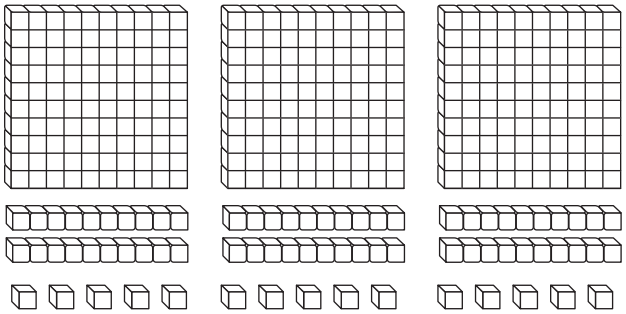

$3.75 \div 3 =$ _____

Divide.

3. $2.4 \div 6 =$ _____

4. $4.9 \div 7 =$ _____

5. $4.92 \div 4 =$ _____

6. $7\overline{)9.24}$

7. $4\overline{)\$7.64}$

8. $52\overline{)140.4}$

© Houghton Mifflin Harcourt Publishing Company

Lesson 5.3

Estimate the quotient.

1. $28.3 \div 9$
2. $74.3 \div 8$
3. $198.4 \div 21$

Lessons 5.5 - 5.7

Use the model to complete the number sentence.

1.

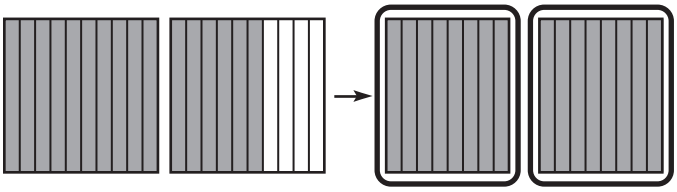

$1.60 \div 0.8 =$ _____
2.

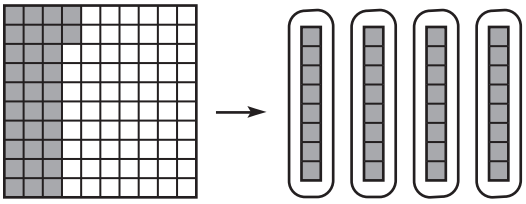

$0.32 \div 0.08 =$ _____

Divide.

3. $3.2 \div 0.8$
4. $8.1 \div 0.9$
5. $1.68 \div 0.56$
6. $0.7\overline{)16.1}$
7. $5.6 \div 0.7$
8. $7.56 \div 0.21$
9. $8\overline{)92}$
10. $11 \div 2.5$
11. $76 \div 8$

Lesson 5.8

1. Quinn spent \$16.49 for 3 magazines and 4 sheets of stickers. The magazines cost \$3.99 each and the sales tax was \$1.02. Quinn also used a coupon for \$1.50 off her purchase. If each sheet of stickers had the same cost, how much did each sheet of stickers cost?

_____

2. Jairo spent \$40.18 on 3 music CDs. Each CD cost the same amount. The sales tax was \$2.33. Jairo also used a coupon for \$1.00 off his purchase. How much did each CD cost?

_____

© Houghton Mifflin Harcourt Publishing Company