Name _____

Place-Value Mystery

Find the number that makes each statement true.

1. $\frac{1}{10}$ of 3,000 is 10 times as much as _____.

2. $\frac{1}{10}$ of _____ is 10 times as much as 8.

3. $\frac{1}{10}$ of 50,000 is 10 times as much as _____.

4. $\frac{1}{10}$ of 400,000 is 10 times as much as _____.

5. 10 times as much as _____ is $\frac{1}{10}$ of 900.

6. 10 times as much as _____ is $\frac{1}{10}$ of 60,000.

7. 10 times as much as 70 is $\frac{1}{10}$ of _____.

8. 10 times as much as 2,000 is $\frac{1}{10}$ of _____.

9. **Write Math** Explain how you solved Exercise 8.

_____

_____

_____

_____

_____

_____

© Houghton Mifflin Harcourt Publishing Company

Place-Value Match

Match the standard form of the number given in Column A with either the word form or the expanded form of the number in Column B.

	Column A	Column B
1.	900,000	thirty million
2.	8,000,000	5 × 1,000,000
3.	30,000,000	six hundred million
4.	2,000,000	eight hundred thousand
5.	100,000	9 × 100,000
6.	5,000,000	three million
7.	60,000,000	sixty million
8.	7,000,000	2 × 1,000,000
9.	800,000	5 × 10,000,000
10.	300,000	3 × 100,000
11.	1,000,000	seven million
12.	50,000,000	one hundred thousand
13.	600,000,000	one million
14.	3,000,000	eight million

15. Write Math Explain the method you used to match the standard form of a number to either its word form or its expanded form.

_____

_____

_____

© Houghton Mifflin Harcourt Publishing Company

Name _____

Using Properties of Operations

First, use one of the properties shown below to complete each equation. Then, match each equation to its property by writing the equation on the line below the property.

$1 \times 17 =$ ____

$9 \times (5 + 3) =$ _____ $+ (9 \times 3)$

____ $\times 29 = 29 \times 3$

$51 +$ ____ $= 39 + 51$

_____ $\times 11 = 13 \times (8 \times 11)$

____ $+ 0 = 49$

$(7 + 6) +$ ____ $= 7 + (6 + 25)$

Associative Property of Addition _____	**Identity Property of Multiplication** _____
Associative Property of Multiplication _____	**Commutative Property of Addition** _____
Commutative Property of Multiplication _____	**Distributive Property** _____
Identity Property of Addition _____	

1. **Stretch Your Thinking** Use the Distributive Property to rewrite and find $4 \times (25 + 4)$.

_____

2. Write Math **Explain** how the Associative Property of Addition is similar to the Associative Property of Multiplication.

_____

_____

© Houghton Mifflin Harcourt Publishing Company

Name _____

Powers and Words

Find the value. Then write the value in word form.

1. $70 \times 10^3 =$ _____

Word form: _____

2. $35 \times 10^2 =$ _____

Word form: _____

3. $14 \times 10^3 =$ _____

Word form: _____

4. $60 \times 10^7 =$ _____

Word form: _____

5. $51 \times 10^4 =$ _____

Word form: _____

6. $24 \times 10^5 =$ _____

Word form: _____

7. $86 \times 10^6 =$ _____

Word form: _____

8. $19 \times 10^7 =$ _____

Word form: _____

9. **Stretch Your Thinking** What is another way to write the number in Exercise 1 using a whole number and a power of 10?

_____

© Houghton Mifflin Harcourt Publishing Company

Name _____

Product Pattern

Look at the pattern of the products below.

$11 \times 11 =$ **121**
$12 \times 11 =$ **132**
$13 \times 11 =$ **143**
$14 \times 11 =$ **154**

Use the pattern above to find the product.

1. $15 \times 11 =$ _____

2. $16 \times 11 =$ _____

3. $17 \times 11 =$ _____

4. $18 \times 11 =$ _____

5. $150 \times 11 =$ _____

6. $120 \times 11 =$ _____

7. $170 \times 11 =$ _____

8. $140 \times 11 =$ _____

9. **Stretch Your Thinking** How does the product $110 \times n$ compare to the product $11 \times n$? (Hint: n represents any number.)

_____

_____

_____

© Houghton Mifflin Harcourt Publishing Company

Name _____

Multiplication Number Puzzle

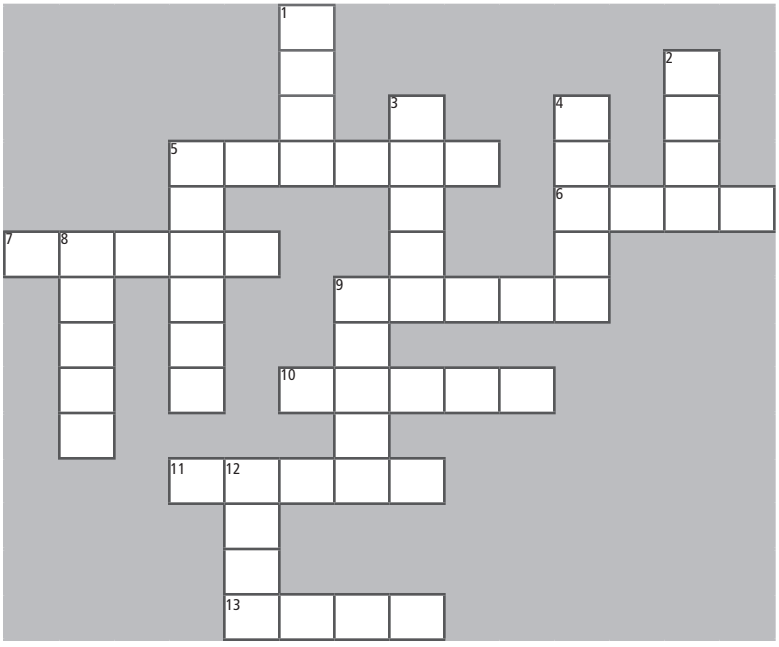

Use the clues to complete the puzzle.

Down

1. 856 × 9 _____

2. 847 × 6 _____

3. 5,082 × 3 _____

4. 7,028 × 6 _____

5. 24,162 × 8 _____

8. 2,127 × 6 _____

9. 3,289 × 5 _____

12. 601 × 6 _____

Across

5. 12,762 × 9 _____

6. 287 × 6 _____

7. 1,326 × 9 _____

9. 4,027 × 4 _____

10. 4,027 × 6 _____

11. 7,028 × 9 _____

13. 1,722 × 4 _____

14. **Stretch Your Thinking** Write a different clue that has the same product as 1,326 × 9.

_____

© Houghton Mifflin Harcourt Publishing Company

Name _____

Unknown Digits Multiplication

Find the unknown digits.

1.

$$\begin{array}{r} \square\,4 \\ \times\ 8\,\square \\ \hline \square\,\square\,\square \\ +\ 2\,7\,2\,0 \\ \hline 2,\,9\,5\,8 \end{array}$$

2.

$$\begin{array}{r} 6\,5 \\ \times\ 7\,\square \\ \hline 5\,\square\,5 \\ +\ 4\,5\,5\,0 \\ \hline 5,\,\square\,3\,5 \end{array}$$

3.

$$\begin{array}{r} 9\,\square \\ \times\ 2\,4 \\ \hline 3\,8\,4 \\ +\ 1\,\square\,2\,0 \\ \hline 2,\,\square\,0\,4 \end{array}$$

4.

$$\begin{array}{r} 8\,\square \\ \times\ 6\,8 \\ \hline 6\,\square\,6 \\ +\ \square\,\square\,2\,0 \\ \hline 5,\,5\,7\,6 \end{array}$$

5.

$$\begin{array}{r} 5\,3\,\square \\ \times\ \square\,7 \\ \hline 3\,7\,\square\,7 \\ +\ 2\,1\,\square\,\square\,0 \\ \hline \square\,4,\,9\,\square\,\square \end{array}$$

6.

$$\begin{array}{r} 2\,4\,6 \\ \times\ \square\,3 \\ \hline 7\,\square\,\square \\ +\ 1\,9\,6\,\square\,0 \\ \hline \square\,\square,\square\,\square\,\square \end{array}$$

7. Stretch Your Thinking What two-digit number multiplied by itself has the product 2,025? **Explain** how you found your answer.

_____

_____

_____

_____

© Houghton Mifflin Harcourt Publishing Company

Number Relationships

Find the unknown number in the group to make related multiplication and division sentences. Write the multiplication and division sentences.

1. 4, ?, 68

_____

_____

_____

_____

2. 5, ?, 65

_____

_____

_____

_____

3. 4, ?, 52

_____

_____

_____

_____

4. 6, ?, 78

_____

_____

_____

_____

5. Write Math Describe how the number sentences in each exercise are related.

_____

_____

_____

6. **Stretch Your Thinking** How can you use inverse operations to write the related multiplication and division sentences?

_____

_____

_____

© Houghton Mifflin Harcourt Publishing Company

Name _____

Simply Put

Solve. You may find it helpful to use the strategy *solve a simpler problem*.

1. Sal's Pizza uses 720 pounds of flour in 4 weeks. Sal's is open 6 days a week and uses the same amount of flour each day. How much flour does Sal's Pizza use in 1 day?

_____

2. In one 8-hour day, 5 barbers gave a total of 120 haircuts. The barbers gave the same number of haircuts per hour. How many haircuts did each barber give per hour?

_____

3. Dan runs Freddy's Deluxe Car Wash. Nine workers wash a total of 369 cars in one week. Suppose the workers all wash the same number of cars. How many cars does each worker wash that week?

_____

4. Ali sells tomatoes to 9 restaurants. Each restaurant buys the same amount of tomatoes each day. Suppose Ali sells 162 pounds of tomatoes one day. How many pounds does she sell to each restaurant?

_____

5. Dr. Barker and two other dentists work in the same office. In one day, the three dentists saw a total of 51 patients. Suppose each dentist saw the same number of patients. How many patients did each dentist see?

_____

6. Micah uses 2 bags of birdseed to fill up 4 bird feeders. How many bags will he need to fill up 40 feeders?

_____

7. **Stretch Your Thinking** When is it helpful to use simpler numbers to solve a problem?

_____

_____

_____

© Houghton Mifflin Harcourt Publishing Company

Name _____

Shopping Expressions

The table shows the prices for certain items at a supermarket. Use the information in the table to write words that match each of the expressions below.

Supermarket Prices	
Item	**Price**
Loaf of bread	$3
Carton of eggs	$2
Box of cereal	$4
Pound of cheese	$5
Gallon of milk	$3
Can of tuna fish	$2

Write a word problem for each expression. The first word problem has been written for you.

1. $7 - 3$

Jerry has $7 to spend at the supermarket. He buys a loaf of bread for $3. How much money does Jerry have now?

2. $(5 \times 2) + 4$

_____

_____

_____

_____

3. $5 + (4 - 1)$

_____

_____

_____

_____

_____

_____

4. $20 - (6 \times 2)$

_____

_____

_____

_____

_____

_____

© Houghton Mifflin Harcourt Publishing Company

Name _____

Order of Operations Game

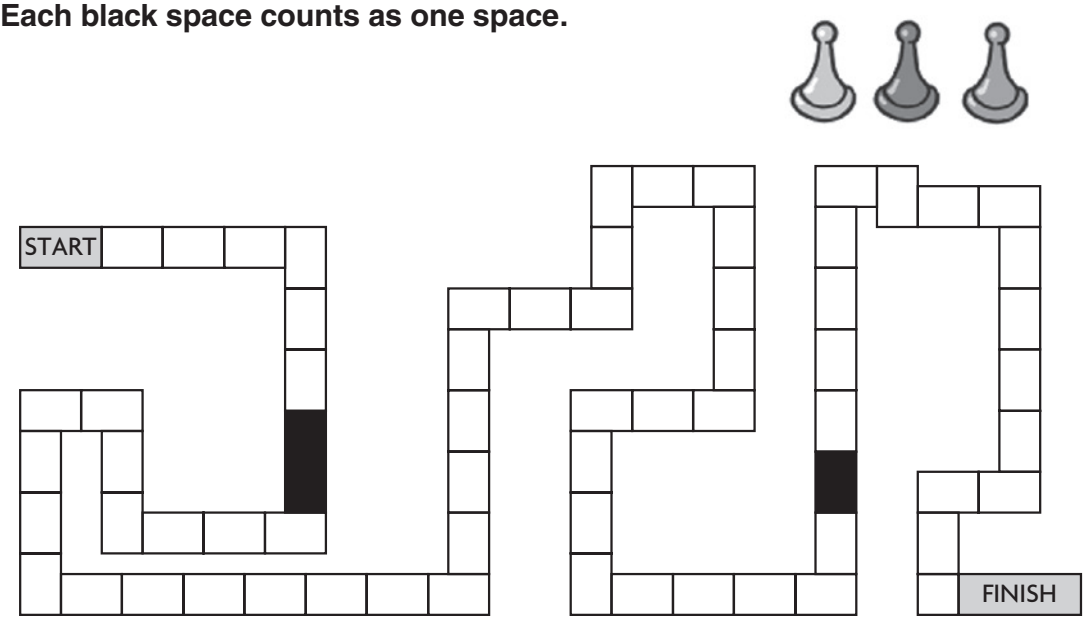

Three players are playing a board game. Complete the exercises below, and move each player's piece the same number of spaces as the answer for the unknown value. Circle the player who wins the game. Each black space counts as one space.

	Player 1	Player 2	Player 3
1.	$(50 - 2) \div 4 =$ ____	$5 + 10 \div 5 =$ ____	$108 \div (27 - 9) =$ ____
2.	$(343 - 5) \div 26 - 11 =$ ____	$(7 \times 7) \div (3 + 4) =$ ____	$6 + 3 - 7 =$ ____
3.	$(55 - 1) \div 9 =$ ____	$(16 \times 3) \div (4 \times 6)$ = ____	$(64 \div 16) \times (11 - 6)$ = ____
4.	$(15 - 36 \div 4) + (9 \times 2)$ = ____	$2 \times (3 + 51 \div 17)$ = ____	$144 - (10 + 4 \times 5 \times 5)$ = ____
5.	$(64 + 6) \div$ (____ $\times 5) = 2$	$81 \div$ (____ $\div 4) = 9$	$(4 \times$ ____$) - (1 + 8 \times 2) = 3$

6. Stretch Your Thinking A fourth player joins the game and is given an expression that moves the game piece directly to the second black space on the board. The expression has a division, a multiplication, and a subtraction operation. Write a possible expression.

© Houghton Mifflin Harcourt Publishing Company

Name _____

Missing Symbols

Write +, −, ×, or ÷ in the ◯ to make each equation true.

1. $6 \times [(7 + 3) \bigcirc (4 \times 2)] = 108$

2. $4 \times [(5 \times 3) + (24 \bigcirc 4)] = 84$

3. $5 \times [(12 \bigcirc 3) - (15 - 9)] = 150$

4. $[(40 + 17) + (27 \div 9)] \bigcirc 5 = 12$

5. $[(8 \times 7) \bigcirc (4 \times 9)] + 15 = 35$

6. $100 \div \{[(5 \times 5) - 6] - (12 \bigcirc 2)\} = 20$

7. $4 \times \{[(8 + 5) \times 4] - [(18 \bigcirc 9) \times 3]\} = 100$

8. $\{[(21 - 9) \bigcirc 2] + [(3 \times 7) - 5]\} \div 8 = 5$

9. **Stretch Your Thinking** Two numbers are unknown in the expression below. If the value of the expression is 98, what are the unknown numbers? (Both numbers are greater than 0.)

$\square \times \{[(12 - 3) \times 3] + (\square \times 6) - 8\}$

© Houghton Mifflin Harcourt Publishing Company